Cambridge Assessment International Education

Cambridge IGCSE™

COMBINED SCIENCE **0653/23**

Paper 2 Multiple Choice (Extended) **May/June 2021**

45 minutes

You must answer on the multiple choice answer sheet.

You will need: Multiple choice answer sheet
Soft clean eraser
Soft pencil (type B or HB is recommended)

INSTRUCTIONS

- There are **forty** questions on this paper. Answer **all** questions.
- For each question there are four possible answers **A**, **B**, **C** and **D**. Choose the **one** you consider correct and record your choice in soft pencil on the multiple choice answer sheet.
- Follow the instructions on the multiple choice answer sheet.
- Write in soft pencil.
- Write your name, centre number and candidate number on the multiple choice answer sheet in the spaces provided unless this has been done for you.
- Do **not** use correction fluid.
- Do **not** write on any bar codes.
- You may use a calculator.

INFORMATION

- The total mark for this paper is 40.
- Each correct answer will score one mark.
- Any rough working should be done on this question paper.
- The Periodic Table is printed in the question paper.

This document has **16** pages. Any blank pages are indicated.

IB21 06_0653_23/2RP
© UCLES 2021

[Turn over

https://xtremepape.rs/

1 Which row links a specialised cell to its correct function?

	specialised cell	function
A	ciliated cell	photosynthesis
B	palisade cell	movement of mucus
C	red blood cell	blood clotting
D	sperm cell	reproduction

2

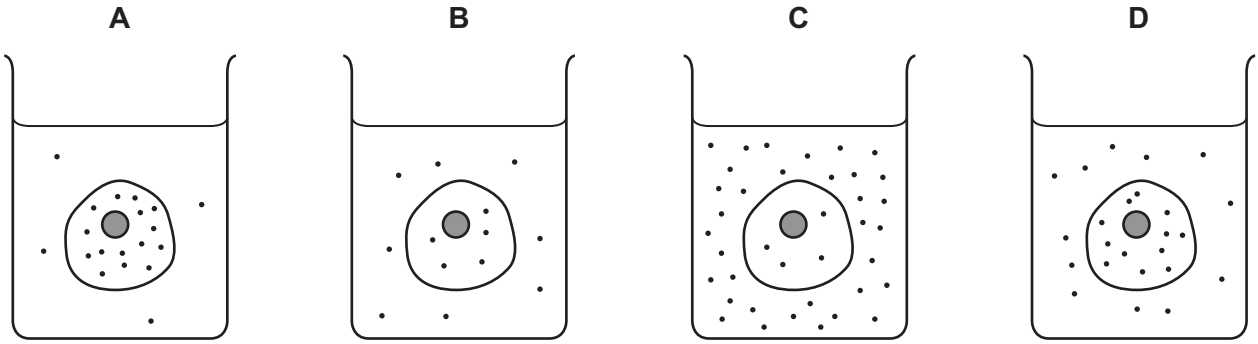

The diagrams represent four similar animal cells immersed in blood plasma.

The black dots represent molecules of dissolved oxygen.

Which cell will have oxygen molecules diffusing into it most rapidly?

3

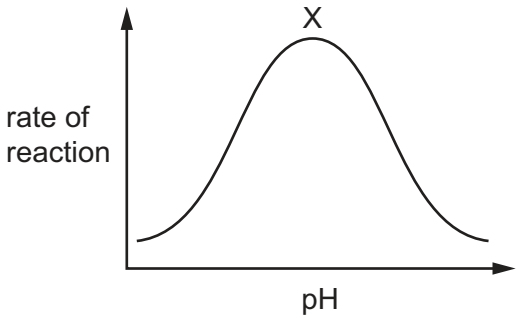

The diagram shows the effect of increasing the pH of an enzyme-controlled reaction.

What is happening at point X?

1 denaturation

2 greatest number of enzyme–substrate complexes

3 increased kinetic energy

A 1 only **B** 2 only **C** 1 and 3 **D** 2 and 3

https://xtremepape.rs/

4 The leaves of plants produce carbohydrates during photosynthesis.

How are these carbohydrates used by the plants?

	for respiration	to make other substances	for storage
A	✓	✗	✗
B	✗	✗	✓
C	✓	✗	✓
D	✓	✓	✓

5 A person has a low level of haemoglobin.

Which row identifies the blood cell that transports oxygen and the nutrient the person is deficient in?

	type of blood cell	nutrient deficiency
A	red	calcium
B	red	iron
C	white	calcium
D	white	iron

6 Most food molecules need to be digested to allow them to be absorbed into the blood.

Which row shows the type of digestion and the change needed to allow absorption to happen?

	type of digestion	change to food molecules
A	chemical	large molecules to small, insoluble molecules
B	chemical	large molecules to small, soluble molecules
C	mechanical	large molecules to small, soluble molecules
D	mechanical	large molecules to small, insoluble molecules

https://xtremepape.rs/

7

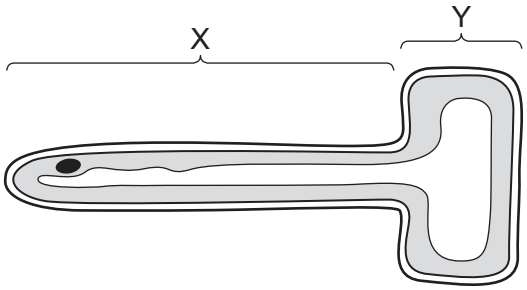

The diagram shows a cross-section of a root hair cell.

Which row identifies the part of the cell with the larger surface area and the correct function?

	part of cell	function
A	X	water and glucose uptake
B	X	water and ion uptake
C	Y	water and glucose uptake
D	Y	water and ion uptake

8 What is the maximum number of carbon dioxide molecules produced when four glucose molecules are used in aerobic respiration?

A 6 **B** 12 **C** 24 **D** 48

9

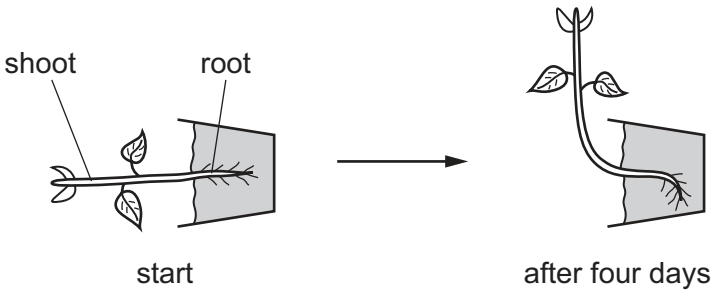

A plant in a pot was placed on its side for four days.

Which row describes the gravitropic response in the root and shoot?

	root	shoot
A	positive	negative
B	negative	positive
C	negative	negative
D	positive	positive

https://xtremepape.rs/

10 During human reproduction an egg fuses with a sperm.

Sometimes the zygote splits into two and produces twins.

Which row describes the formation of these twins?

	original zygote produced by	twins
A	asexual reproduction	genetically identical
B	sexual reproduction	genetically identical
C	asexual reproduction	genetically different
D	sexual reproduction	genetically different

11

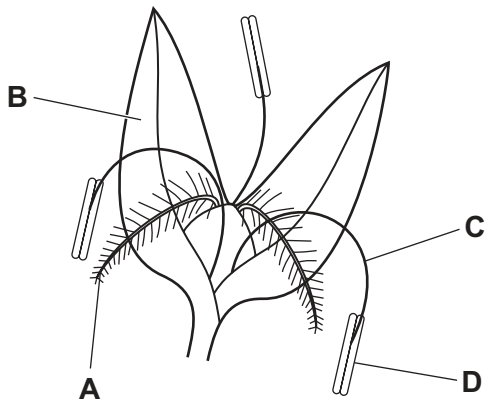

The diagram shows a wind-pollinated flower.

Which label identifies a stigma?

12 In which food chain does the final consumer receive the most energy from the producer?

A producer → primary consumer → secondary consumer → tertiary consumer → quaternary consumer

B producer → primary consumer → secondary consumer → tertiary consumer

C producer → primary consumer → secondary consumer

D producer → primary consumer

13 Which process takes carbon dioxide out of the air?

A combustion

B decomposition

C photosynthesis

D plant respiration

https://xtremepape.rs/

14 The melting point and boiling point of oxygen and nitrogen are shown.

	melting point / °C	boiling point / °C
oxygen	–219	–183
nitrogen	–210	–196

A sealed flask contains a mixture of oxygen and nitrogen.

Which diagram shows the arrangement of oxygen and nitrogen particles at –190 °C?

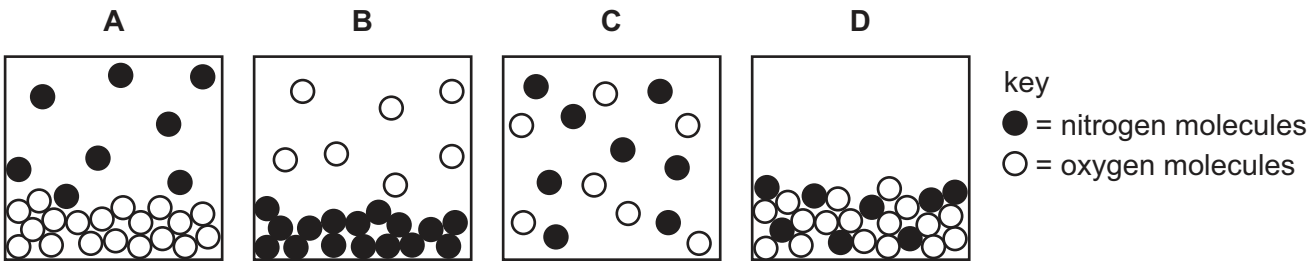

15 During a chromatography investigation, colour X moves 4.5 cm up the chromatography paper from the base line.

The R_f value of colour X is 0.59.

What is the distance moved by the solvent in this experiment?

A 2.7 cm **B** 4.5 cm **C** 7.6 cm **D** 10.3 cm

16 What is an example of a physical change?

A carbon dioxide turning limewater milky

B the crystallisation of copper(II) sulfate from solution

C the electrolysis of molten lead(II) bromide

D the thermal decomposition of calcium carbonate

17 Water has the chemical formula H_2O.

Which statement is correct?

A Pure water is a mixture because it contains hydrogen and oxygen.

B Pure water is an element because it contains only one type of molecule.

C Salt water is a compound because it contains salt and water.

D Salt water is a mixture because it contains salt and water.

https://xtremepape.rs/

18 When water boils it changes from a liquid to a gas.

Which statement about this process is correct?

A It is endothermic because it requires energy to break covalent bonds.

B It is endothermic because energy is needed to break attractive forces between molecules.

C It is exothermic because it requires energy to break attractive forces between atoms.

D It is exothermic because energy is given out when bonds form.

19 In the reaction between an acid and a metal, the rate of reaction decreases as the reaction proceeds.

A student suggests three reasons why the rate of this reaction decreases.

1 The concentration of the acid decreases as it gets used up.

2 The energy needed to break bonds is used up as the products form.

3 The surface area of the metal decreases as it gets smaller.

Which reasons are correct?

A 1, 2 and 3 **B** 1 and 2 only **C** 1 and 3 only **D** 2 and 3 only

20 Iron is extracted from its oxide using carbon monoxide. The equation is shown.

$$Fe_2O_3 + 3CO \rightarrow 2Fe + 3CO_2$$

Which row identifies the reducing agent and explains how it acts as a reducing agent?

	reducing agent	explanation
A	Fe_2O_3	it loses mass to become Fe
B	Fe_2O_3	it loses oxygen to become Fe
C	CO	it gains mass to become CO_2
D	CO	it removes oxygen from Fe_2O_3

21 Substances that react together to make zinc salts are listed.

1 zinc carbonate and hydrochloric acid

2 zinc oxide and sulfuric acid

3 zinc and nitric acid

4 zinc hydroxide and hydrochloric acid

Which substances produce water when they react?

A 1, 2 and 3 **B** 1, 2 and 4 **C** 1 and 2 only **D** 3 and 4

https://xtremepape.rs/

22 Which two substances form a white precipitate when they are mixed?

A barium chloride and hydrochloric acid

B barium chloride and nitric acid

C silver nitrate and hydrochloric acid

D silver nitrate and nitric acid

23

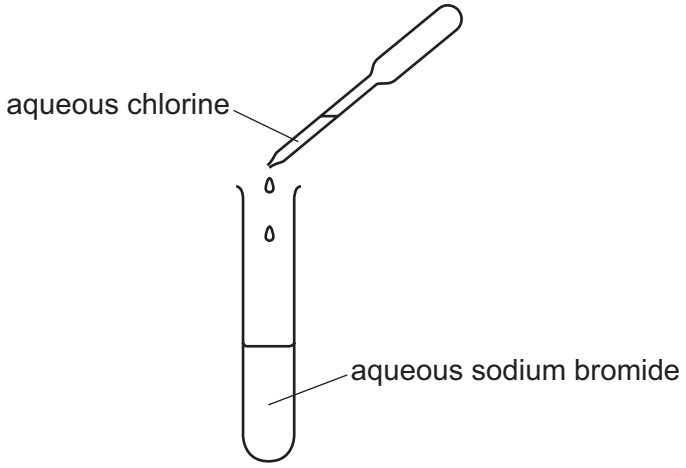

Aqueous chlorine is added to aqueous sodium bromide.

Which statement about the reaction is correct?

A The solution turns orange because bromine is formed.

B The solution turns orange because bromide ions are reduced.

C The solution remains colourless because bromine is less reactive than chlorine.

D The solution remains colourless because chlorine is reduced.

24 How does the character of the elements change across a period of the Periodic Table from left to right?

A acidic to basic

B basic to acidic

C metallic to non-metallic

D non-metallic to metallic

https://xtremepape.rs/

25 Four metals, W, X, Y and Z, are added to aqueous solutions of their salts.

W displaces Y.

Y displaces X.

Z displaces Y but does not displace W.

Which row shows the reactivity order of the metals?

	least reactive	→		most reactive
A	X	Y	Z	W
B	X	Z	Y	W
C	W	Y	Z	X
D	W	Z	Y	X

26 Which statement about greenhouse gases is correct?

A Greenhouse gases cause acid rain.

B The combustion of fossil fuels produces greenhouse gases.

C Nitrogen is a greenhouse gas.

D Greenhouse gases are removed from the atmosphere by respiration.

27 Which type of compound contains only carbon and hydrogen?

A carbohydrate

B carbonate

C hydrocarbon

D hydroxide

28 Which change **cannot** be caused by a force acting on an object?

A change of mass

B change of motion

C change of shape

D change of size

https://xtremepape.rs/

29

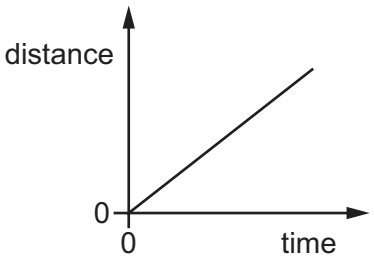

Diagram 2 and diagram 3 are speed–time graphs.

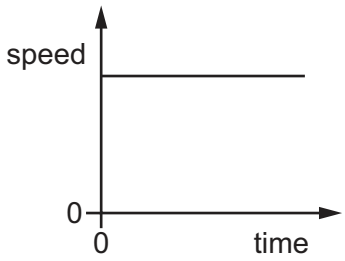

diagram 1

Diagram 1 is a distance–time graph.

diagram 2

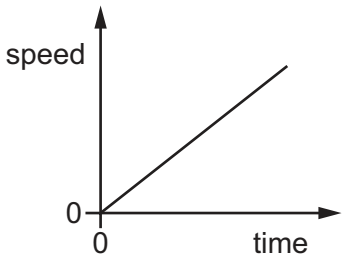

diagram 3

Which of the diagrams represents the motion of an object moving with a non-zero constant acceleration?

A 1 and 3 **B** 1 only **C** 2 only **D** 3 only

30 A student does 10 J of work when lifting an object through a vertical distance of 2.0 m.

What is the size of the force that the student exerts on the object?

A 0.20 N **B** 5.0 N **C** 12 N **D** 20 N

31 Which source of energy is non-renewable?

A chemical energy stored in fossil fuels

B energy stored in waves

C energy stored in water behind a hydroelectric dam

D wind energy

32 Cold water evaporates as molecules leave it.

Which molecules leave the water and from which part of the water do they leave?

	molecules that leave the water	where they leave from
A	least energetic	the surface only
B	least energetic	throughout the water
C	most energetic	the surface only
D	most energetic	throughout the water

https://xtremepape.rs/

33 A heater creates a convection current in a room.

What happens to air as it is heated?

A It contracts and its density decreases.

B It contracts and its density increases.

C It expands and its density decreases.

D It expands and its density increases.

34 Which row gives an example of a transverse wave and a longitudinal wave?

	transverse	longitudinal
A	light wave	radio wave
B	radio wave	sound wave
C	sound wave	light wave
D	sound wave	radio wave

35 Which diagram shows a converging lens being used to produce the largest virtual image?

(Every point labelled F is a principal focus.)

A

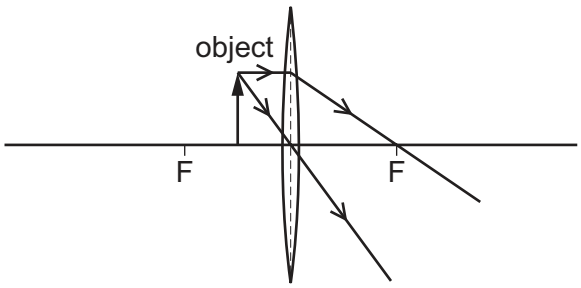

B

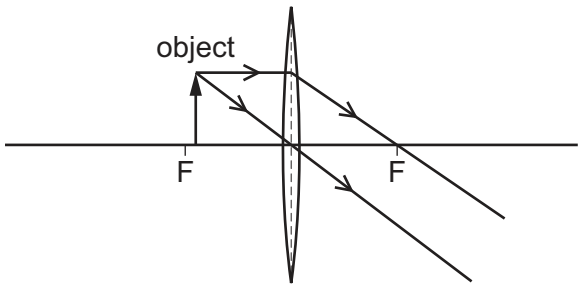

C

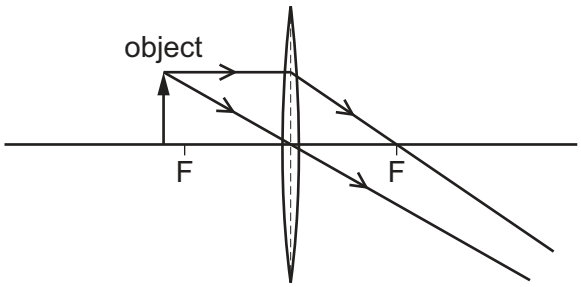

D

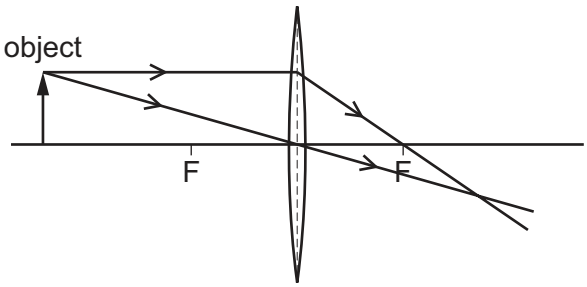

https://xtremepape.rs/

36 The speed of sound in air is approximately 330 m / s.

The speed of sound in water is approximately 1500 m / s.

What is a possible speed of sound in solid iron?

A 120 m / s **B** 330 m / s **C** 1200 m / s **D** 5100 m / s

37

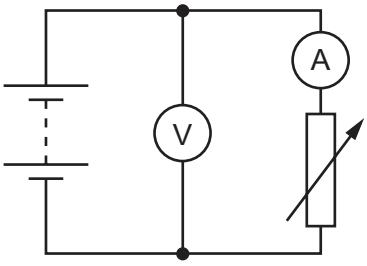

The diagram represents a circuit that includes a battery, an ammeter, a voltmeter and a variable resistor.

What happens to the readings on the meters as the resistance of the variable resistor is increased?

	ammeter reading	voltmeter reading
A	decreases	decreases
B	decreases	stays constant
C	increases	decreases
D	increases	stays constant

38

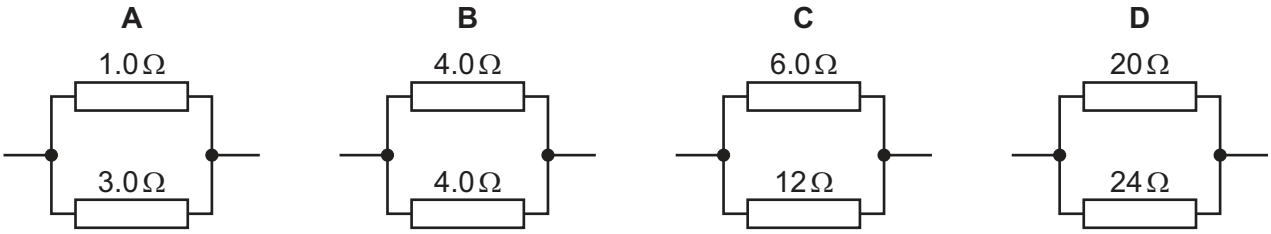

Which combination of resistors has a combined resistance of 4.0 Ω?

39 A lamp is labelled 12 V, 25 W.

How much electrical energy does the lamp transfer in 4.0 minutes when it is operating at its normal brightness?

A 100 J **B** 1200 J **C** 6000 J **D** 72 000 J

https://xtremepape.rs/

40

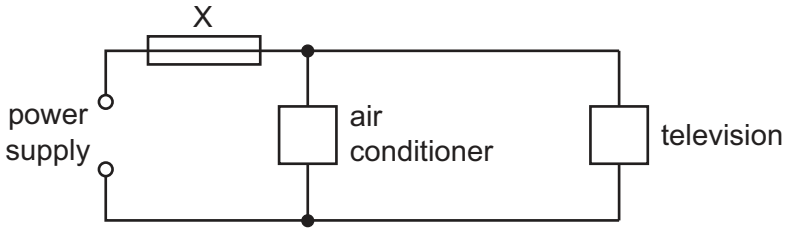

An air conditioner and a television are both connected to the same electrical circuit.

The current in the air conditioner is 9.0 A and the current in the television is 2.0 A.

Several different fuses are available.

Which fuse should be connected at X?

A 1 A **B** 3 A **C** 7 A **D** 13 A

https://xtremepape.rs/

BLANK PAGE

https://xtremepape.rs/

BLANK PAGE

Permission to reproduce items where third-party owned material protected by copyright is included has been sought and cleared where possible. Every reasonable effort has been made by the publisher (UCLES) to trace copyright holders, but if any items requiring clearance have unwittingly been included, the publisher will be pleased to make amends at the earliest possible opportunity.

To avoid the issue of disclosure of answer-related information to candidates, all copyright acknowledgements are reproduced online in the Cambridge Assessment International Education Copyright Acknowledgements Booklet. This is produced for each series of examinations and is freely available to download at www.cambridgeinternational.org after the live examination series.

Cambridge Assessment International Education is part of the Cambridge Assessment Group. Cambridge Assessment is the brand name of the University of Cambridge Local Examinations Syndicate (UCLES), which itself is a department of the University of Cambridge.

© UCLES 2021

https://xtremepape.rs/

The Periodic Table of Elements

Key

atomic number
atomic symbol
name
relative atomic mass

Group	I	II											III	IV	V	VI	VII	VIII
							1 H hydrogen 1											2 He helium 4
	3 Li lithium 7	4 Be beryllium 9											5 B boron 11	6 C carbon 12	7 N nitrogen 14	8 O oxygen 16	9 F fluorine 19	10 Ne neon 20
	11 Na sodium 23	12 Mg magnesium 24											13 Al aluminium 27	14 Si silicon 28	15 P phosphorus 31	16 S sulfur 32	17 Cl chlorine 35.5	18 Ar argon 40
	19 K potassium 39	20 Ca calcium 40	21 Sc scandium 45	22 Ti titanium 48	23 V vanadium 51	24 Cr chromium 52	25 Mn manganese 55	26 Fe iron 56	27 Co cobalt 59	28 Ni nickel 59	29 Cu copper 64	30 Zn zinc 65	31 Ga gallium 70	32 Ge germanium 73	33 As arsenic 75	34 Se selenium 79	35 Br bromine 80	36 Kr krypton 84
	37 Rb rubidium 85	38 Sr strontium 88	39 Y yttrium 89	40 Zr zirconium 91	41 Nb niobium 93	42 Mo molybdenum 96	43 Tc technetium –	44 Ru ruthenium 101	45 Rh rhodium 103	46 Pd palladium 106	47 Ag silver 108	48 Cd cadmium 112	49 In indium 115	50 Sn tin 119	51 Sb antimony 122	52 Te tellurium 128	53 I iodine 127	54 Xe xenon 131
	55 Cs caesium 133	56 Ba barium 137	57–71 lanthanoids	72 Hf hafnium 178	73 Ta tantalum 181	74 W tungsten 184	75 Re rhenium 186	76 Os osmium 190	77 Ir iridium 192	78 Pt platinum 195	79 Au gold 197	80 Hg mercury 201	81 Tl thallium 204	82 Pb lead 207	83 Bi bismuth 209	84 Po polonium –	85 At astatine –	86 Rn radon –
	87 Fr francium –	88 Ra radium –	89–103 actinoids	104 Rf rutherfordium –	105 Db dubnium –	106 Sg seaborgium –	107 Bh bohrium –	108 Hs hassium –	109 Mt meitnerium –	110 Ds darmstadtium –	111 Rg roentgenium –	112 Cn copernicium –		114 Fl flerovium –		116 Lv livermorium –		

lanthanoids	57 La lanthanum 139	58 Ce cerium 140	59 Pr praseodymium 141	60 Nd neodymium 144	61 Pm promethium –	62 Sm samarium 150	63 Eu europium 152	64 Gd gadolinium 157	65 Tb terbium 159	66 Dy dysprosium 163	67 Ho holmium 165	68 Er erbium 167	69 Tm thulium 169	70 Yb ytterbium 173	71 Lu lutetium 175
actinoids	89 Ac actinium –	90 Th thorium 232	91 Pa protactinium 231	92 U uranium 238	93 Np neptunium –	94 Pu plutonium –	95 Am americium –	96 Cm curium –	97 Bk berkelium –	98 Cf californium –	99 Es einsteinium –	100 Fm fermium –	101 Md mendelevium –	102 No nobelium –	103 Lr lawrencium –

The volume of one mole of any gas is 24 dm^3 at room temperature and pressure (r.t.p.).

© UCLES 2021

https://xtremepape.rs/